Parallel and Perpendicular: Part 1 Name _____

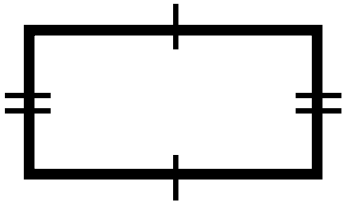

How many **sets** of parallel and perpendicular sides does each shape have?

Sets of parallel sides: 2

Sets of perpendicular sides: 4

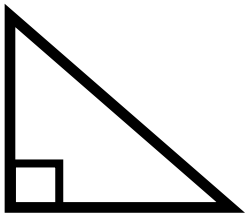

Sets of parallel sides: 0

Sets of perpendicular sides: 1

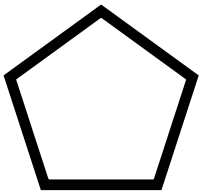

Sets of parallel sides: _____

Sets of perpendicular sides: _____

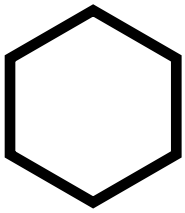

Sets of parallel sides: _____

Sets of perpendicular sides: _____

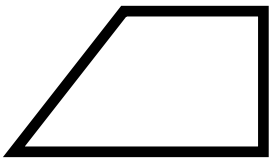

Sets of parallel sides: _____

Sets of perpendicular sides: _____

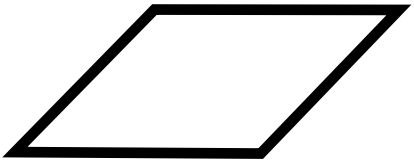

Sets of parallel sides: _____

Sets of perpendicular sides: _____